Which Is Bigger?

Circle the figure that is **BIG** in each box.

W w	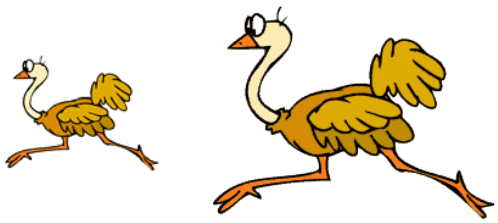
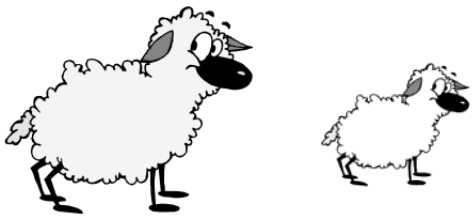	N n
A a	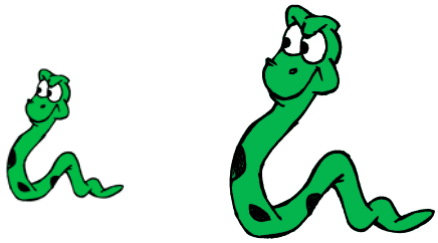
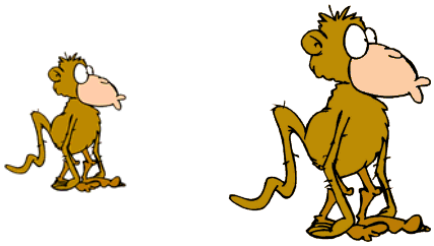	k K
s S	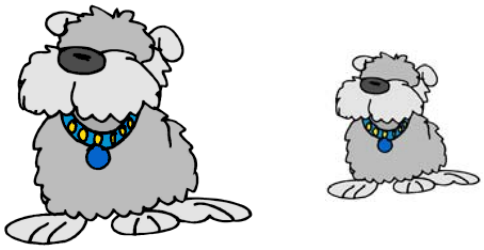