Con-tents of the Tents

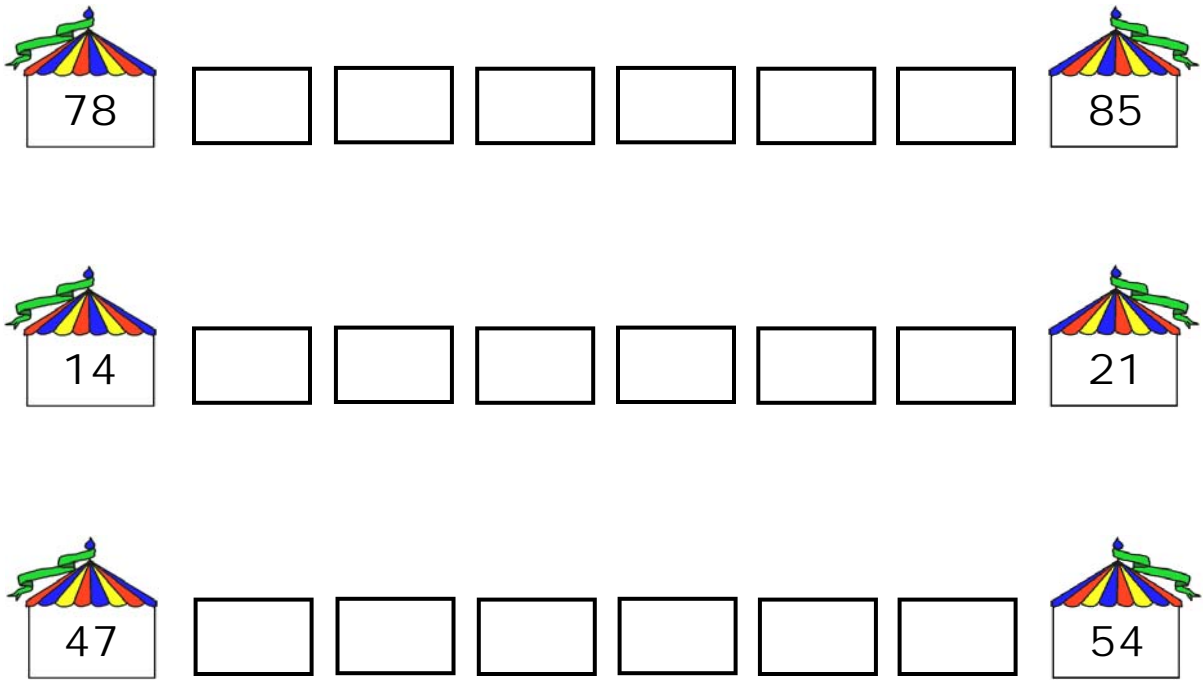

Fill in the missing consecutive numbers that fall between the tents on the ends of each row.

To which tent does each group of elephants belong?

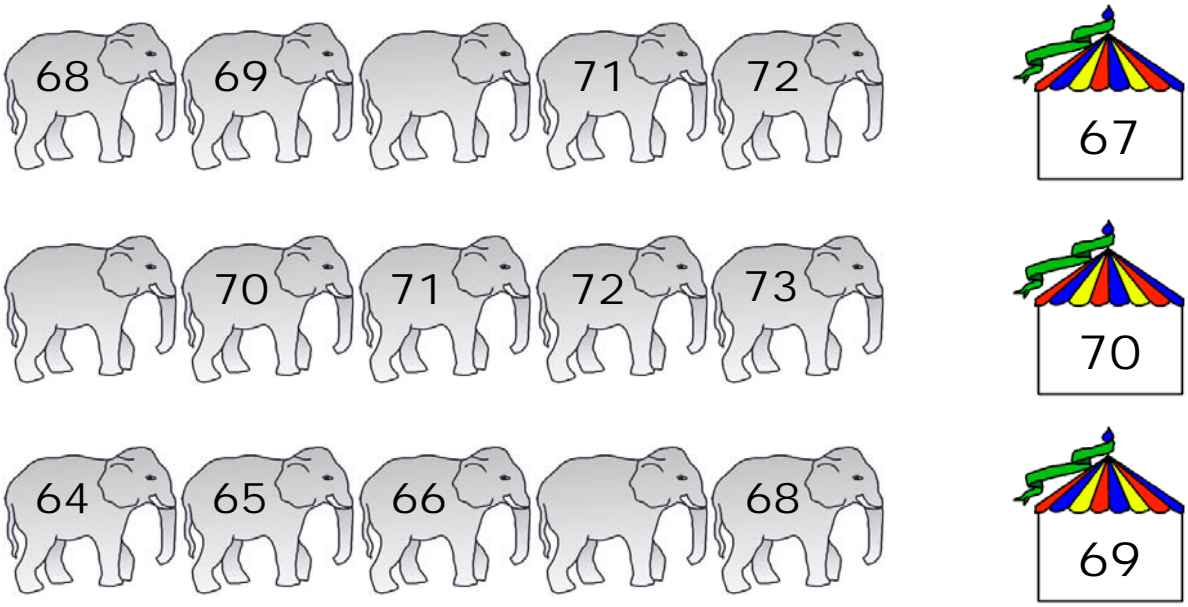

Find the missing consecutive number for each group of elephants in the tents to the left.

Copyright © 2005 Fran Hilgendorf